# Reading a Venn Diagram

Name:

**Use the diagram to solve each problem.**

**1)**

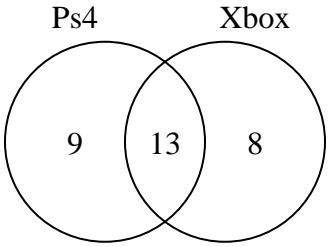

The diagram below shows the game consoles students owned.

How many people did not own both a Ps4 and a Xbox?

**2)**

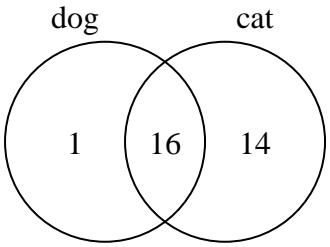

The diagram below shows the pets students in a class owned.

How many people had only a cat?

**3)**

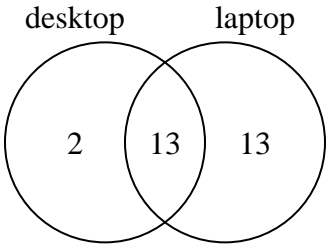

The diagram below shows the types of computers students owned.

How many students owned a laptop computer?

**4)**

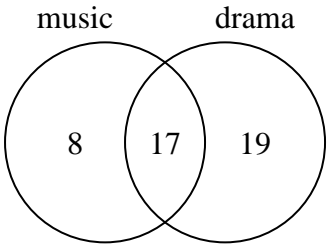

The diagram below shows the classes students are taking.

How many students are not taking both music and drama?

**5)**

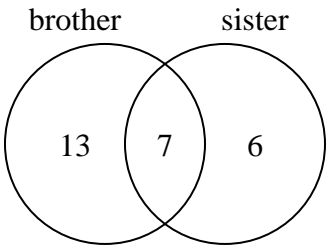

The diagram below shows the gender of students siblings.

How many students had both a brother and a sister?

**6)**

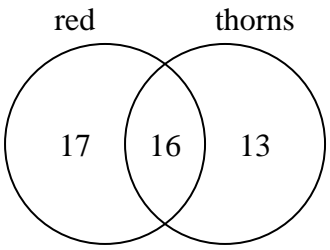

The diagram below shows the attributes of flowers in a flower shop.

How many flowers were only red?

**Answers**

1. _____
2. _____
3. _____
4. _____
5. _____
6. _____



| 1-6 | 83 | 67 | 50 | 33 | 17 | 0 |
|---|---|---|---|---|---|---|

Reading a Venn Diagram

Name: **Answer Key**

**Use the diagram to solve each problem.**

**1)**

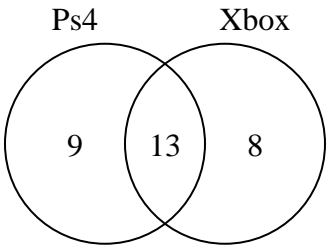

The diagram below shows the game consoles students owned.

How many people did not own both a Ps4 and a Xbox?

**2)**

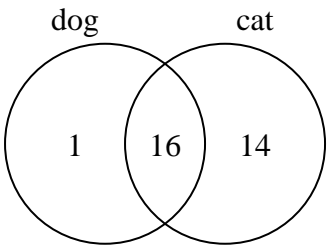

The diagram below shows the pets students in a class owned.

How many people had only a cat?

**3)**

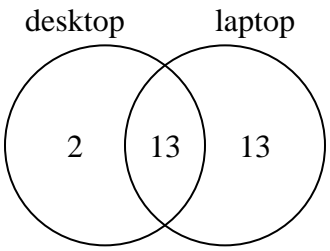

The diagram below shows the types of computers students owned.

How many students owned a laptop computer?

**4)**

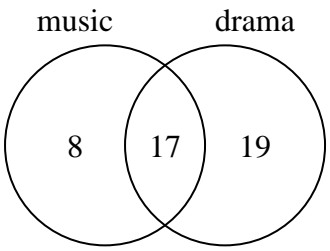

The diagram below shows the classes students are taking.

How many students are not taking both music and drama?

**5)**

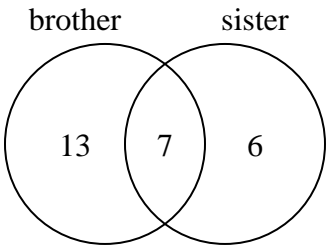

The diagram below shows the gender of students siblings.

How many students had both a brother and a sister?

**6)**

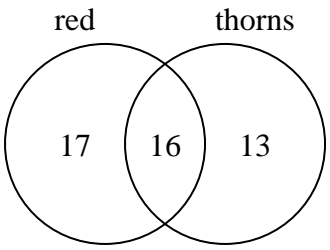

The diagram below shows the attributes of flowers in a flower shop.

How many flowers were only red?

**Answers**

1. 17
2. 14
3. 26
4. 27
5. 7
6. 17



| 1-6 | 83 | 67 | 50 | 33 | 17 | 0 |
|---|---|---|---|---|---|---|